Homework

Name: _____

Remember that if you get stuck, you can go onto the relevant exercises on www.achildsguideto.com → Maths.

1.

Round the following to the nearest...

Number	Nearest whole	Nearest 10	Nearest 100	Nearest 1000
4351.9				
3619.9				

2.

Partition 6704.3

3.

Smallest

Largest

33 3.3 303 330

30.3 3.03

4.

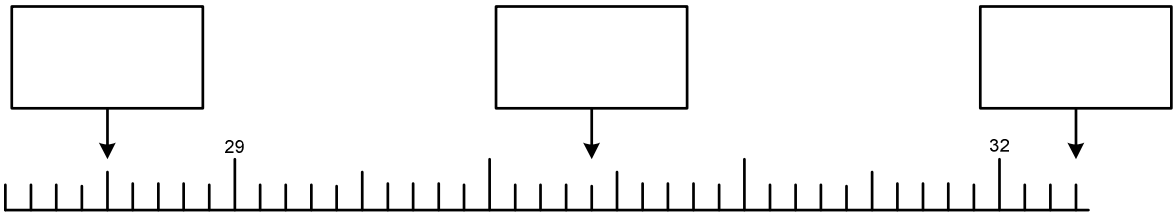

Write the numbers, as decimals, indicated by the arrows.

5.

Ellie went shopping. He bought 5 kg of apples, 2 kg of carrots and two loaves of white bread. How much did he spend?

Price List

Carrots per kg ……50p
Potatoes per kg ….30p
White bread …… £1.00
Brown bread £1.10
Apples per kg …... 90p

£

Show your working and put your answer in the box on the right.

6.

Calculate 41 + 16 + 1.4

Show your working and put your answer in the box on the right.

7.

Calculate 18 + 1.6 + 1.4 + 7.9

Show your working and put your answer in the box on the right.

8.

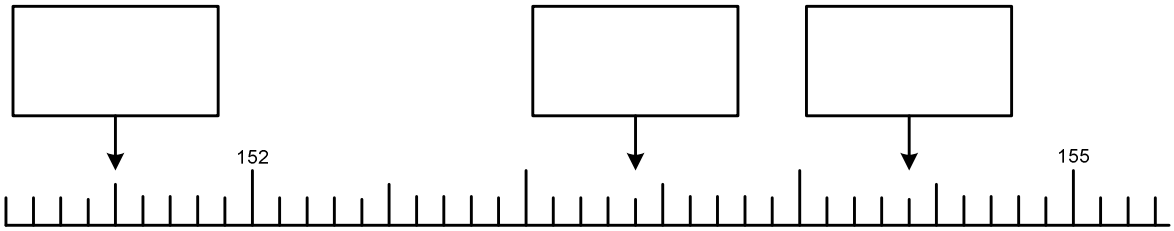

Write the numbers, as decimals, indicated by the arrows.

9.

Partition 7008.7

10.

Round the following to the nearest...

Number	Nearest whole	Nearest 10	Nearest 100	Nearest 1000
238.7				
6694.3				